Name _____

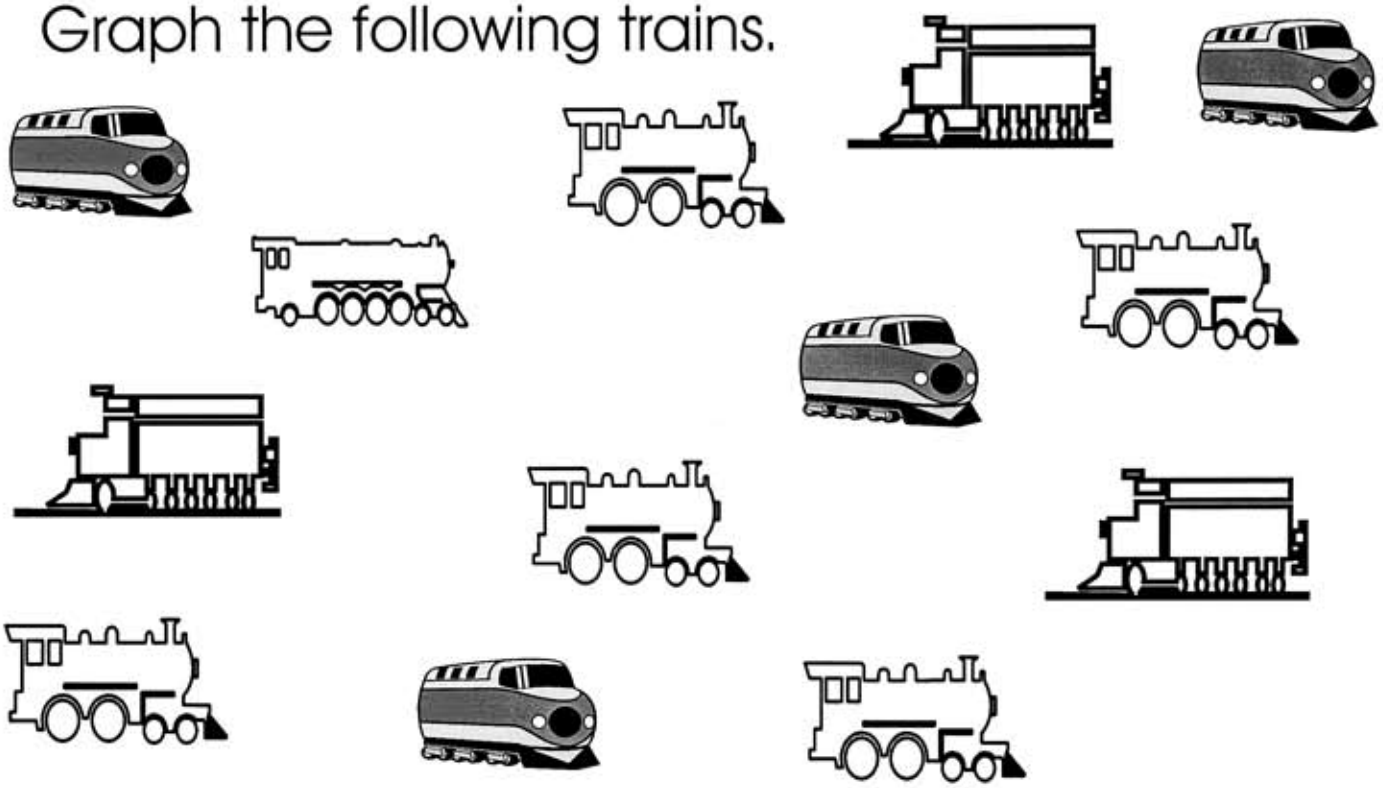

Graph the following trains.

5				
4				
3				
2				
1				
	A	B	C	D

Objective: The student will complete and interpret a graph.

© 2002 Kim Weaver